Complete the table. Use equipment to help you.

Representation	Description
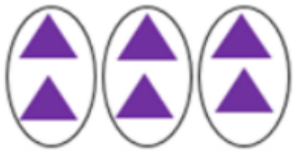	There are ____ altogether. There are ____ equal groups of ____
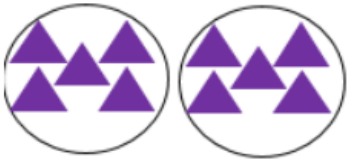	There are ____ altogether. There are ____ equal groups of ____
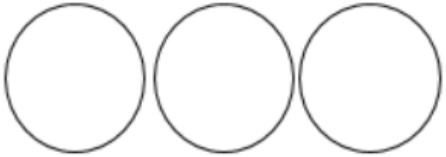	15 has been sorted into 3 equal groups of 5
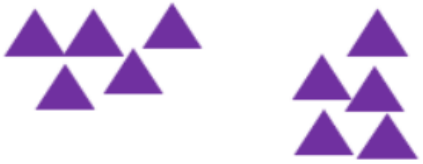	____ has been sorted into ____ equal groups of ____